Sam Sells Seashells

Count how many seashells are sold by the seashore.

Directions: Add the numbers found in the two small seashells then jot down the answer on the big seashell.

12 + 19 =

29 + 62 =

73 + 45 =

38 + 54 =

27 + 16 =

54 + 36 =

Sarah Wilson
TRAVEL LIFE CHILDREN
www.travellifechildren.com

Sam Sells Seashells

Count how many seashells are sold by the seashore.

Directions: Add the numbers found in the two small seashells then jot down the answer on the big seashell.

2 + 9 =

9 + 10 =

3 + 4 =

8 + 2 =

2 + 6 =

4 + 36 =

Sarah Wilson
TRAVEL LIFE CHILDREN
www.travellifechildren.com